Επαναληπτικό μάθημα για το 1ο κεφάλαιο

Όνομα:……

1. Μέτρησε πόσα πραγματάκια είναι κάθε φορά.

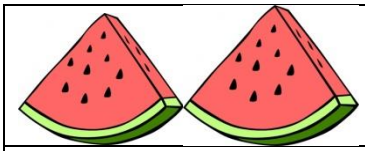	
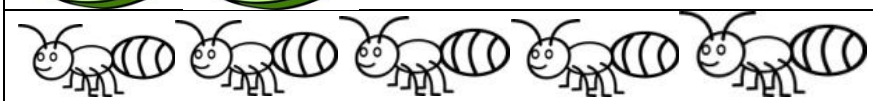	
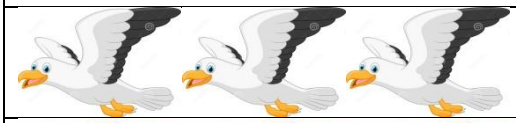	
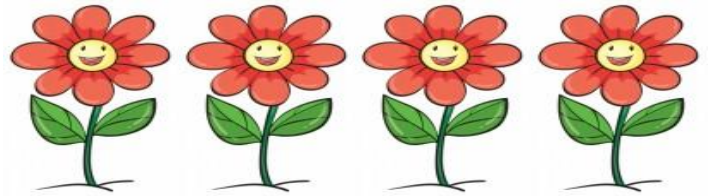	
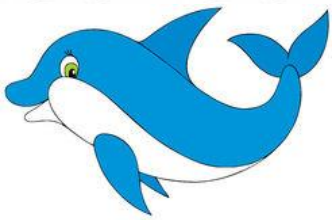	

2. Συμπλήρωσε ή αφαίρεσε όσα χρειάζεται για να γίνουν όλα όσα λέει στο κουτάκι.

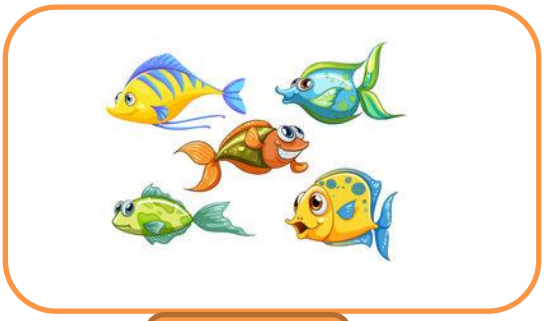

3

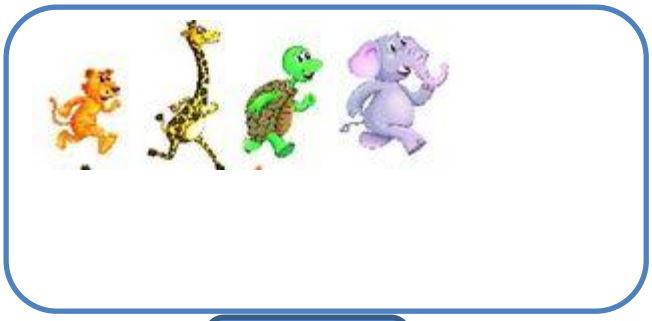

5

3.

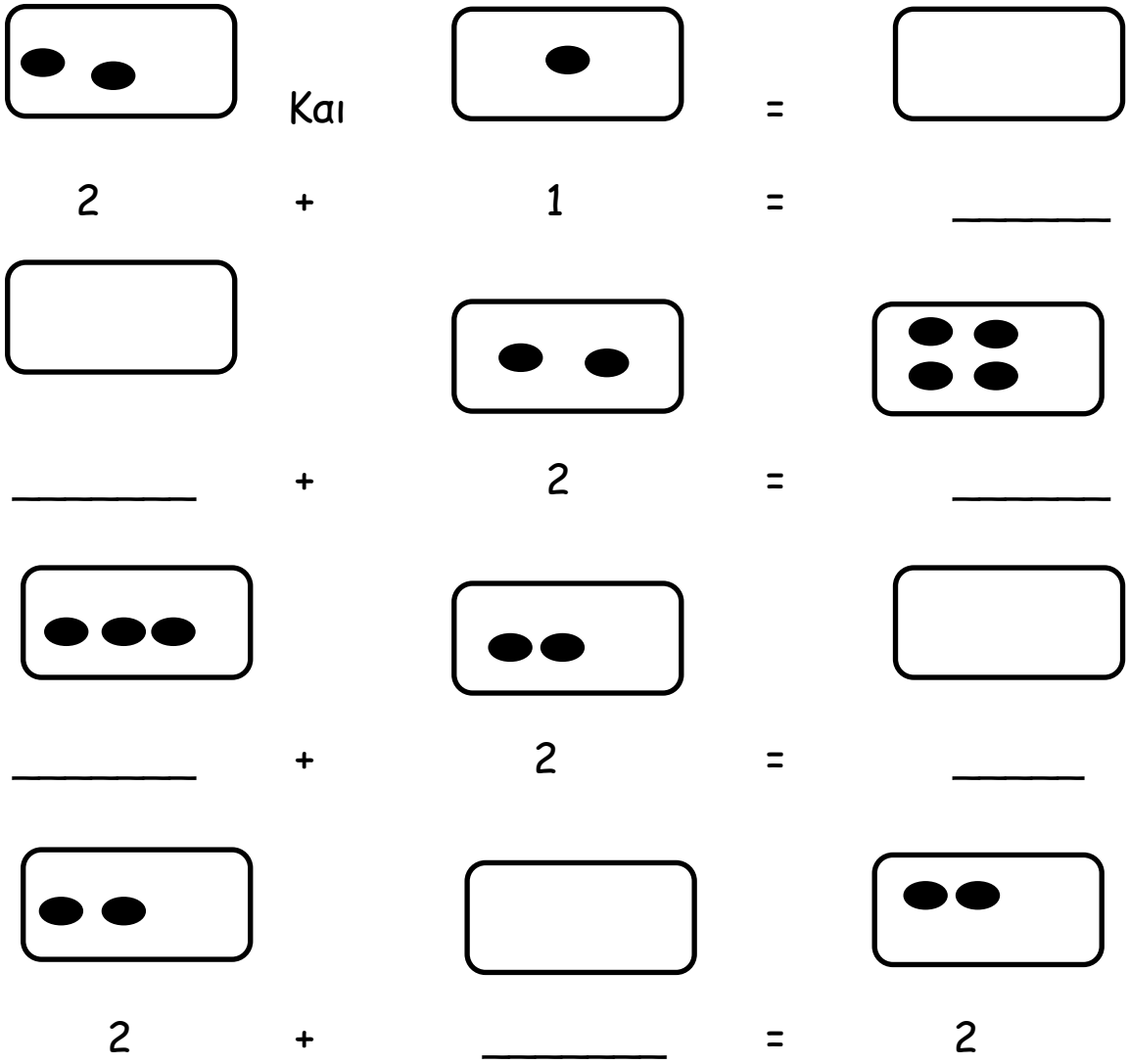

Συμπλήρωσε ότι λείπει.